Sample Pages from

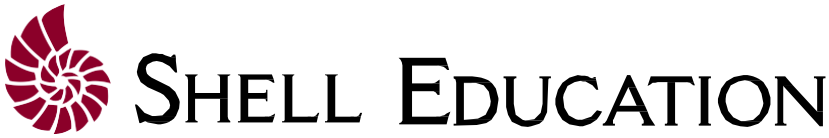

a division of **Teacher Created Materials**

Thanks for checking us out. Please call us at 877-777-3450 with questions or feedback, or to order this product. You can also order this product online at www.tcmpub.com/shell-education.

For correlations to State Standards, please visit:
www.tcmpub.com/teachers/correlations

Shell Professional and Strategy Resources:
www.tcmpub.com/teachers/professional-resources/correlations

Shell Education

Conquering Second Grade

GRADE 2

Reading
Mathematics
Science
Social Studies
Writing

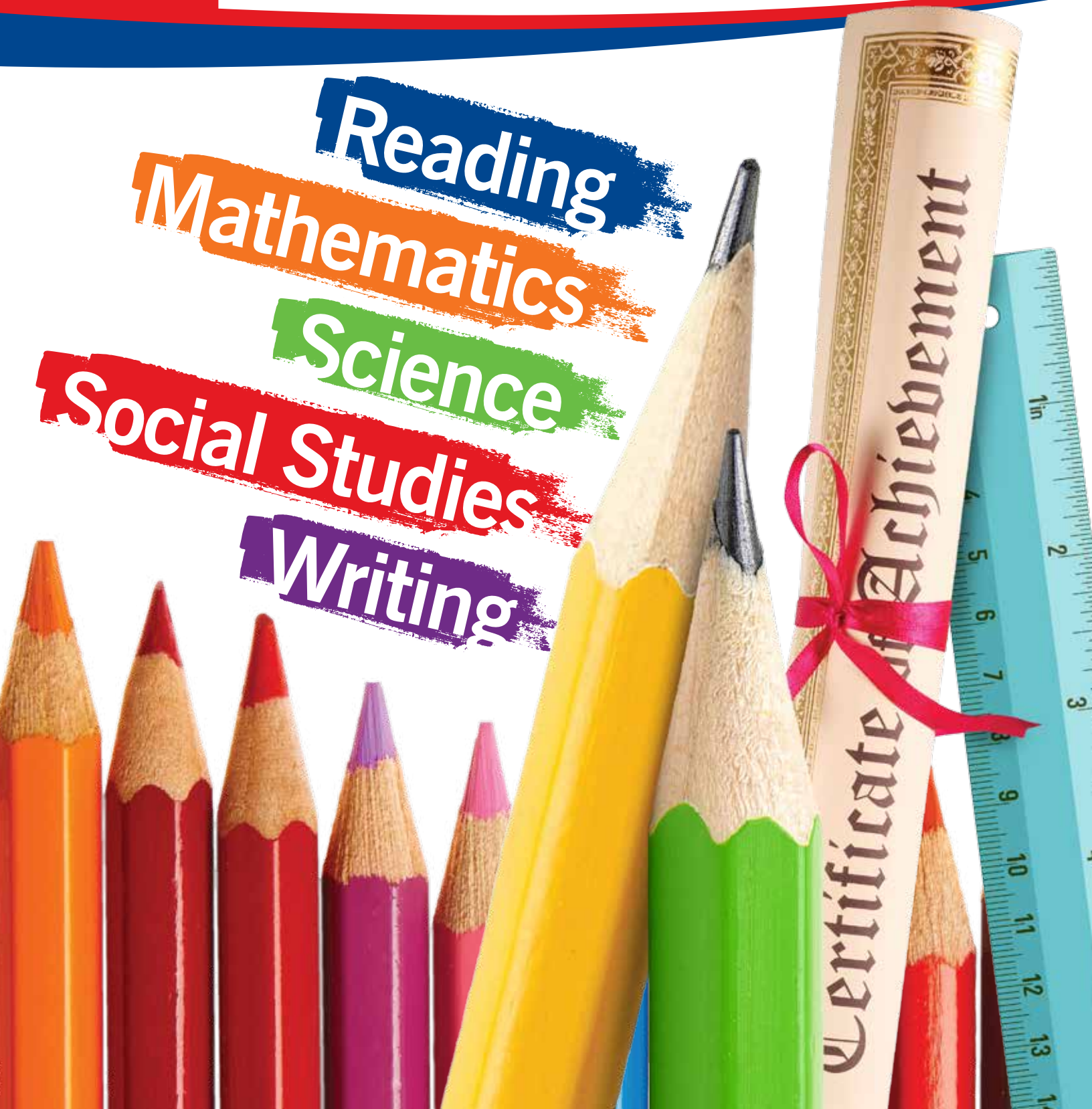

Table of Contents

Introduction
Family Letter 4
Suggested Family Activities. 5

Unit 1
Language Arts 7–12
Mathematics 13–16
Social Studies 17
Science. 18
Critical Thinking. 19
Game 20
Extension Activities 21

Unit 2
Language Arts 22–27
Mathematics 28–31
Social Studies 32
Science. 33
Critical Thinking. 34
Game 35
Extension Activities 36

Unit 3
Language Arts 37–42
Mathematics 43–46
Social Studies 47
Science. 48
Critical Thinking. 49
Game 50
Extension Activities 51

Unit 4
Language Arts 52–57
Mathematics 58–61
Social Studies 62
Science. 63
Critical Thinking. 64
Game 65
Extension Activities 66

Unit 5
Language Arts 67–72
Mathematics 73–76
Social Studies 77
Science. 78
Critical Thinking. 79
Game 80
Extension Activities 81

Unit 6
Language Arts 82–87
Mathematics 88–91
Social Studies 92
Science. 93
Critical Thinking. 94
Game 95
Extension Activities 96

Unit 7
Language Arts 97–102
Mathematics 103–106
Social Studies 107
Science. 108
Critical Thinking. 109
Game 110
Extension Activities 111

Unit 8
Language Arts 112–117
Mathematics 118–121
Social Studies 122
Science. 123
Critical Thinking. 124
Game 125
Extension Activities 126

Unit 9
Language Arts 127–132
Mathematics 133–136
Social Studies 137
Science. 138
Critical Thinking. 139
Game 140
Extension Activities 141

Unit 10
Language Arts 142–147
Mathematics 148–151
Social Studies 152
Science. 153
Critical Thinking. 154
Game 155
Extension Activities 156

Appendix
Answer Key 157
Skills and Standards in This Book . . . 165
Certificate of Achievement 168

Dear Family,

Welcome to *Conquering Second Grade*. Second grade will be an exciting and challenging year for your child. This book is designed to supplement the concepts your child is learning in second grade and to strengthen the connection between home and school. The activities in this book are based on today's standards and provide practice in reading, word study, language, writing, mathematics, social studies, and science. It also features fun, yet challenging, critical-thinking activities and games. In addition to the activity sheets in this book, the end of each section also provides engaging extension activities.

Your child should complete one unit per month, including the extension activities. This will allow your child to think about grade-level concepts over a longer period of time. This also ensures that the book can be completed in one school year.

Keep these tips in mind as you work with your child this year:

- Set aside specific times each week to work on the activities.
- Have your child complete one or two activities each time rather than an entire unit at one time.
- Keep all practice sessions with your child positive and constructive. If the mood becomes tense or if you and your child get frustrated, set the book aside and find another time to practice.
- Help your child with instructions, if necessary. If your child is having difficulty understanding what to do, work through some of the problems together.
- Encourage your child to do his or her best work, and compliment the effort that goes into learning.

Enjoy the time learning with your child during second grade. Summer will be here before you know it!

Sincerely,

The Shell Education Staff

© Shell Education

Directions: Read the text, and answer the questions.

Max's Cars

Max loves his toy cars. Sometimes, he plays with them for hours. He has all different kinds of cars. Some of them are race cars, and others are trucks. He plays many different games with them. His friends like cars, too, so they trade cars with each other. Max prefers his cars to any other toy in the house.

1. What does Max like to play with more than his toy cars?
   - (A) clocks
   - (B) trucks
   - (C) games
   - (D) nothing

2. What is the main idea?
   - (A) Max has friends.
   - (B) Max likes race cars.
   - (C) Max loves his toy cars.
   - (D) Max trades cars.

3. Which word has the same root word as *preferred*?
   - (A) performed
   - (B) preference
   - (C) referred
   - (D) referee

4. Which of these words means *preferred*?
   - (A) asked
   - (B) favored
   - (C) chose
   - (D) decided

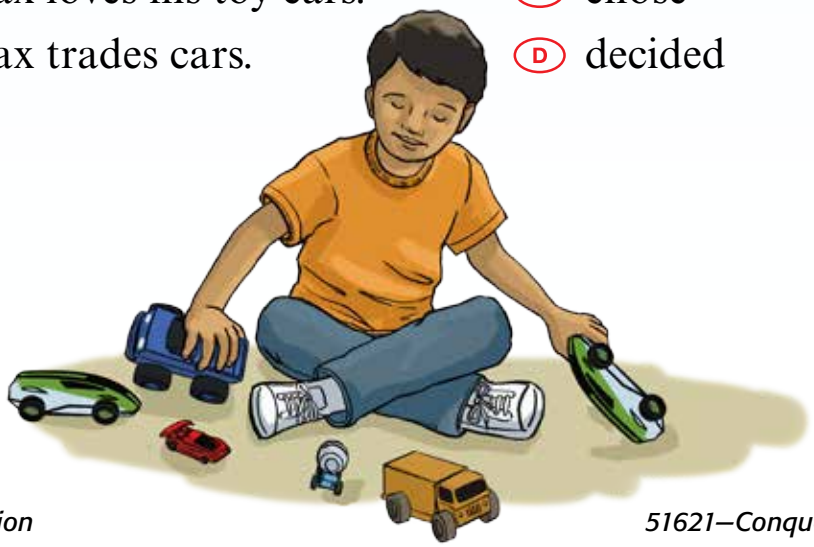

Directions: Read the text, and answer the questions.

Different Flags

There are many different kinds of flags. They are usually in the shape of a rectangle, but some are squares or triangles. A flag can be held, or it can be flown. Some flags are even twirled! Flags wave in the wind. They have all sorts of designs on them. People hang flags to show respect. They may want to honor a special day.

1. Which is the best new title for the text?
   - (A) "Flag Time"
   - (B) "Show Respect"
   - (C) "Flags for All Reasons"
   - (D) "Twirling"

2. According to this text, how are flags used?
   - (A) They are held.
   - (B) They are flown.
   - (C) They are twirled.
   - (D) all of the above

3. How many syllables are in the word *designs*?
   - (A) one syllable
   - (B) two syllables
   - (C) three syllables
   - (D) four syllables

4. What else is in the shape of a rectangle?
   - (A) a door
   - (B) a clock
   - (C) a pizza slice
   - (D) a cupcake

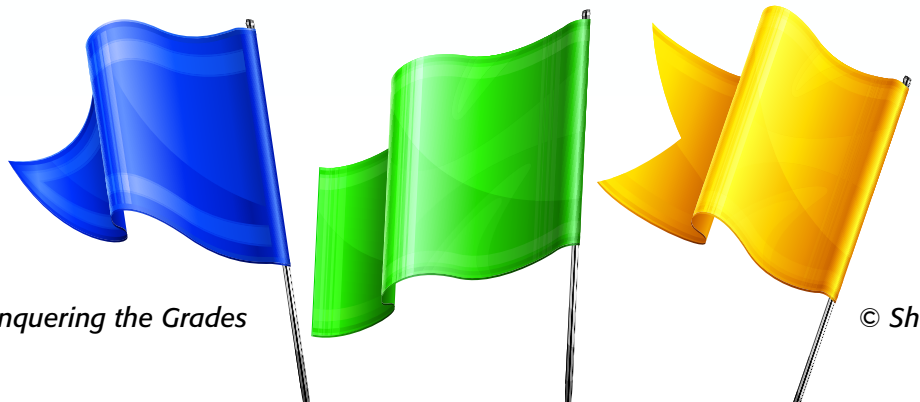

© Shell Education

Directions: Read each set of words. Circle the word from the Word Bank. Then, use that word in a sentence.

Word Bank

• saw	• earth	• light	• thought	• under
• city	• eye	• head	• story	• start

1. light, long, right

_____

_____

2. eye, down, most

_____

_____

3. over, any, city

_____

_____

4. start, just, old

_____

_____

Directions: Fill in the bubble next to the correct answer.

1. Which shows a correct singular and plural?
   - (A) one car/two cars
   - (B) one table/two table
   - (C) one cats/two cats

2. What would you call a large number of flowers?
   - (A) a group of flowers
   - (B) a bouquet of flowers
   - (C) a herd of flowers

3. Many plural nouns end in *–s* or *–es*. Which noun does not follow this rule?
   - (A) toe
   - (B) finger
   - (C) foot

4. What would you call a large amount of ants?
   - (A) an army of ants
   - (B) a herd of ants
   - (C) a flock of ants

5. Many plural nouns end in *–s* or *–es*. Which noun does not follow this rule?
   - (A) sheep
   - (B) hat
   - (C) adult

6. Many plural nouns end in *–s* or *–es*. Which noun does not follow this rule?
   - (A) cat
   - (B) table
   - (C) man

7. Which shows a correct singular and plural?
   - (A) foot/foots
   - (B) child/children
   - (C) fish/fishs

8. What would you call a group of islands?
   - (A) a chain of islands
   - (B) a herd of islands
   - (C) a flock of islands

© Shell Education

Directions: Think about what happens during a bad day. Write two things in each box that might make a day feel bad.

When you get up, …

_____ _____

When you arrive at school, …

_____ _____

At lunch, …

_____ _____

After school, …

_____ _____

In the evening, …

_____ _____

Directions: Have you ever had a bad day? Describe what happened and what you did to make the day better. Draw a picture to go with your narrative. Use your notes on page 41 to help you.

Remember!

A strong narrative:

- tells a story
- has a beginning, a middle, and an end
- includes descriptive details

© Shell Education

Directions: Solve each problem.

1.

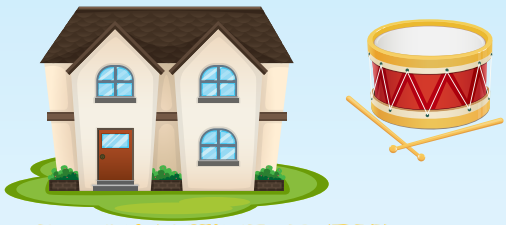

Circle the object that is shorter than 1 meter in height.

2.

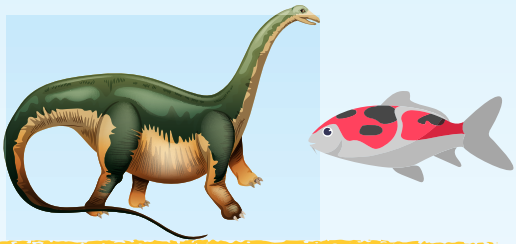

Circle the object that would be taller than 1 meter.

3. Is an elephant taller or shorter than 1 yard?

_____

4.

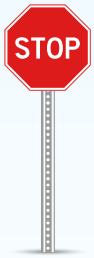

Circle the best estimate for the height.

10 meters 2 meters

5.

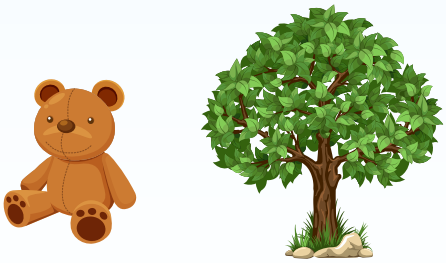

Circle the object that is shorter than 1 meter.

6. Is a door less than 1 meter or more than 1 meter?

_____

7.

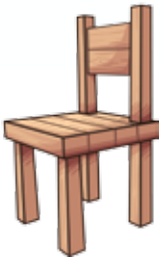

Circle the best estimate.

1 meter 5 meters

Directions: Solve each problem.

1.

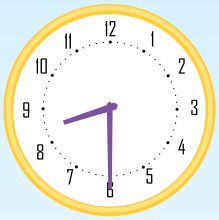

Write the time shown.

half past _____

2.

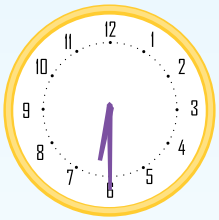

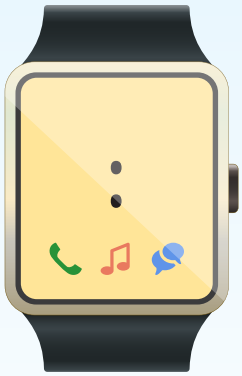

Write the time.

3.

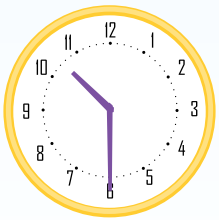

Write the time shown.

half past _____

4.

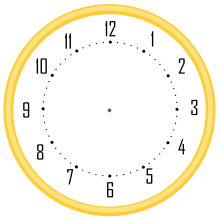

Show 1:00.

5.

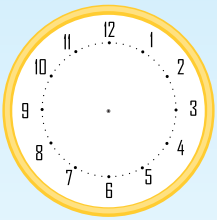

Show 4:30.

6.

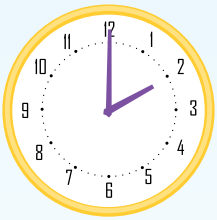

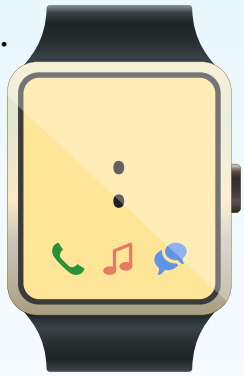

Write the time.

7.

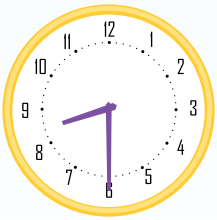

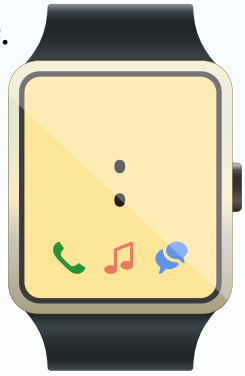

Write the time.

8.

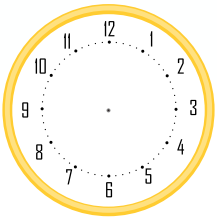

Show 7:30.

© Shell Education

Directions: Read and solve the problem.

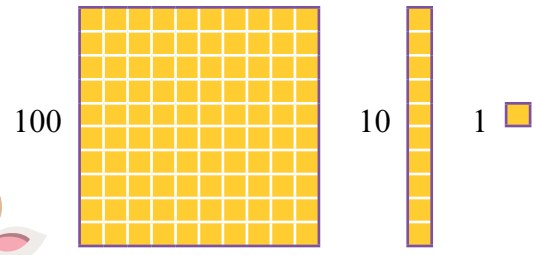

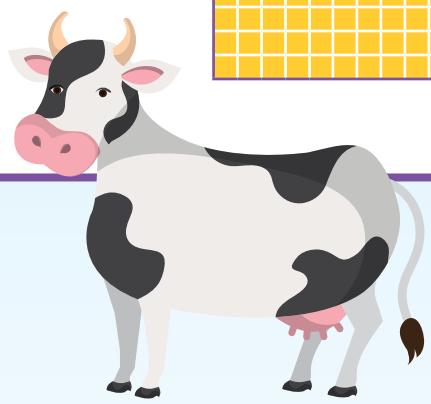

Mr. Rios has two cows on his farm. One cow weighs 732 pounds. Another cow weighs 832 pounds. Compare the weights using >, <, or =.

1. What do you know about the problem?

_____

_____

2. What do you need to find?

_____

_____

3. How many hundreds, tens, and ones are in 732 and 832?

732 = _____ hundreds _____ tens _____ ones

832 = _____ hundreds _____ tens _____ ones

4. 732 ◯ 832

Directions: Read and solve the problem.

Problem: Mr. Andrews has two cows on his farm. One cow weighs 951 pounds. Another cow weighs 915 pounds. Compare the weights using >, <, or =.

List What You Know	Make a Plan
Solve the Problem	**Look Back and Explain**
_____ ☐ _____	

© Shell Education

Directions: Draw a map of your neighborhood in the grid below. Use symbols to show your home, stores, and parks. Label your symbols in the key.

Map Key

Directions: Check the moon once a week for four weeks. Draw it each week.

Week 1	Week 2
Week 3	**Week 4**

What conclusions can you draw?

_____

_____

_____

_____

© Shell Education

Directions: Create a secret code with numbers or symbols. Assign one number or symbol to each letter of the alphabet. Then, use your code to write a secret message.

A	B	C	D	E	F	G	H	I	J	K	L	M
N	**O**	**P**	**Q**	**R**	**S**	**T**	**U**	**V**	**W**	**X**	**Y**	**Z**

Your Message

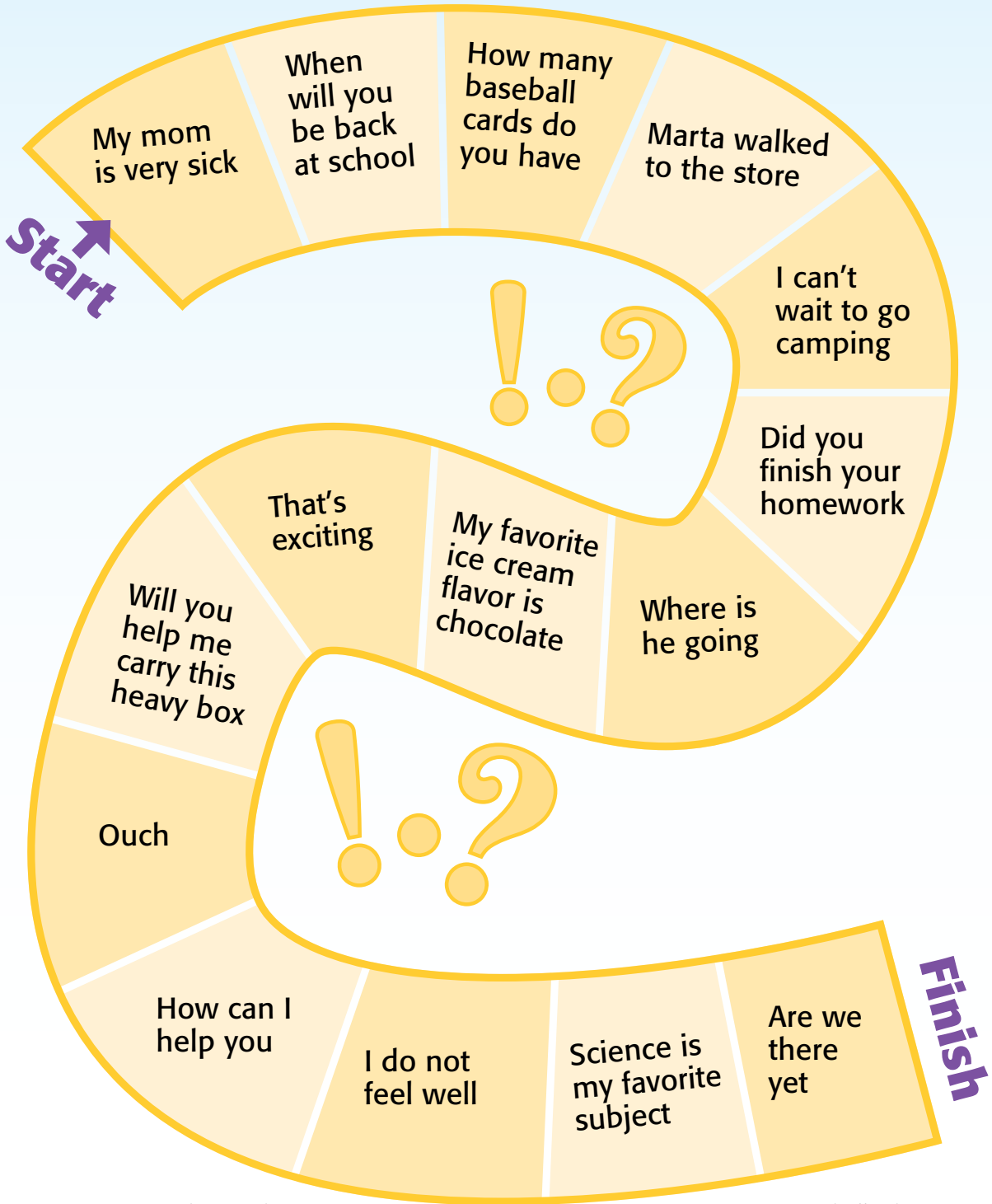

Directions: Play the game with a partner. Each player should place a small object at the start. Take turns rolling a number cube. Move your object the number of spaces that you roll. In the space that you land, tell which punctuation mark (. ? !) completes the sentence. If you are correct, stay on that space. If you answer incorrectly, move back one space. The first player to reach the finish line wins.

© Shell Education

High-Frequency Words Activity

Use magnetic letters or letter tiles to create each word from the Word Bank on page 39. Read each word aloud.

Mathematics Activity

Choose five items from your home. Estimate the length of each item. Then, use a ruler or a tape measure to find the actual length of each item.

Problem-Solving Activity

Look for numbers around your home or neighborhood. Compare the numbers to determine which are greater.

Social Studies Activity

Draw and label a map of your bedroom. Be sure to include doors, windows, and furniture. Use a key to describe any symbols you use.

Critical-Thinking Activity

Give your code from page 49 to a family member. Ask him or her to write a sentence with your code. Then, decode the sentence.

Listening-and-Speaking Activity

Choose a favorite animal. Record yourself discussing at least two facts about that animal. Use at least two adjectives to describe the animal.